Indian School Talent Search Exam (ISTSE)

Sample Paper (Paper Based Exam) – Class 2

Total Questions: 35, Total Marks: 100

Instructions:

1. Duration of the test is 60 minutes.
2. Total marks are 100.
3. Questions paper contains 35 Questions.
4. The question numbers
    - 1 to 6 belong to "Mental and Logical Ability"
    - 7 to 14 belong to Mathematics
    - 15 to 22 belong to Science
    - 23 to 30 belong to English and
    - 31 to 35 are "Scholars Section"
5. Each question carries negative marking.
6. Please leave the question in case you are not sure about answer.
7. Un- attempted questions do not attract negative marking.
8. Answers are to be given on a separate OMR sheet.
9. Rough work can be done anywhere in the booklet but not on the OMR sheet/loose paper.

Section-1, Mental and Logical Ability

(2 marks for correct answer. 0.50 mark will be deducted for wrong answer)

1.

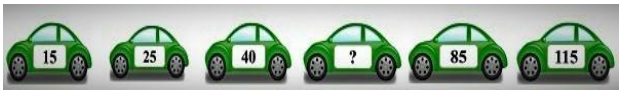

Find the missing term in the pattern below.

a) 58
b) 90
c) 65
d) 60

2. Which figure is different from the others?

a) 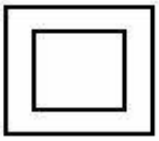

b) 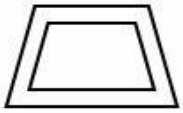

c) 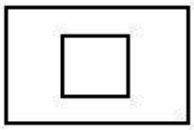

d) 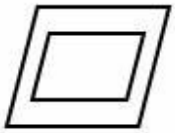

Copyright © https://istse.org

3. How many times does digit 7 occur in counting from 7 to 80?
   a) 15
   b) 17
   c) 20
   d) 18

4. Find the 11th letter to the left of 20th letter from left in the English alphabet.

A B C D E F G H I J K L M N O P Q R S T U V W X Y Z

   a) K
   b) I
   c) D
   d) J

5. Which of the following figure gives INCORRECT numbers relation?

a) 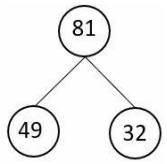

b) 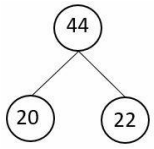

c) 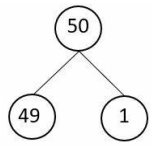

d) 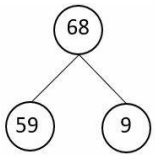

6.

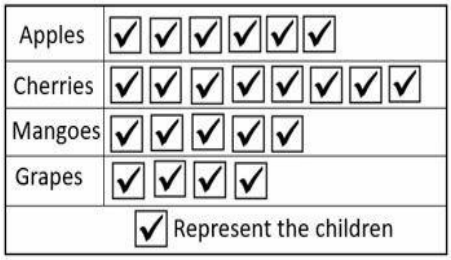

Given below pictograph shows the type of fruits liked by the children.

Question: - If 8 more children like Apples than Grapes, how many children does each ✓ stand for?

   a) 2
   b) 5
   c) 4
   d) 3

Section-2, Mathematics

(3 marks for correct answer. 0.75 mark will be deducted for wrong answer)

7. Which number is 5 tens 4 ones more than 51 tens?
   a) 654
   b) 645
   c) 546
   d) 564

8. Akshay bought 2 items from his school bookshop. The items cost 50 in all.

Toy car	Rs 35
Story book	Rs 25
Pencil box	Rs 15
Water bottle	Rs 20

Question: - Which 2 items did he buy?

a) A toy car and a storybook
b) A pencil box and a water bottle
c) A pencil box and a storybook
d) Two story books

9. Prisha drinks 8 litres of water every day. How many litters of water did she drink in 5 days?
a) 32 litres
b) 40 litres
c) 42 litres
d) 24 litres

10. How many numbers are there between 10 and 100 having the same digit in ones and tens place?

a) 6
b) 9
c) 7
d) 8

11. There were 143 men, 211 women and rest were children in a party of 599 people.

How many children were there?

a) 599
b) 354
c) 388
d) 245

12. How many zeros are there in ten hundred?

a) Four
b) Two
c) Three
d) One

13. Sam has 224 toy soldiers. He has 98 more toy soldiers than Vinay. How many toy soldiers do they have altogether?

a) 322
b) 250
c) 350
d) 126

14. What is the common digit at the ones place in the given numbers 346, 846, 246, 146, 546?

a) 2
b) 6
c) 8
d) 4

Section-3, Science

(3 marks for correct answer. 0.75 mark will be deducted for wrong answer)

15.

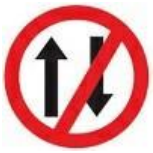

Fill the correct option.

The sign below indicates

a) No parking
b) No entry
c) No pedestrian
d) One-way

16. Match the following:

	Column I		Column I
1	Nail must be	a	to stay active
2	Exercise helps us	b	twice a day
3	Without rest	c	kept short and clean
4	We must brush our teeth	d	We feel tired

a) 1-a, 2-b, 3-c, 4-d
b) 1-b, 2-d, 3-a, 4-c
c) 1-d, 2-c, 3-a, 4-b
d) 1-c, 2-a, 3-d, 4-b

17. Name the only bird that can fly backwards?
a) Hummingbird
b) Pigeon
c) Owl
d) Parrot

18. Which of the following is the dwarf planet?
a) Pluto
b) Mars
c) Venus
d) Uranus

19. Fill the correct option.

Which of the following statements about the moon is Not true?

a) It is smaller than the Earth
b) It gives out its own light
c) It has no air and water
d) It is the satellite of the Earth

20.

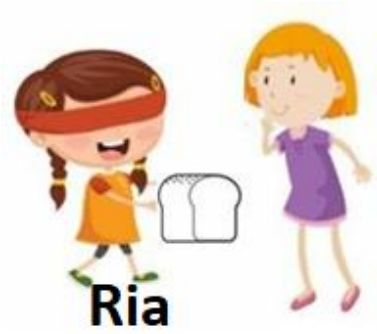

Which of these holds true for the given situation?
1. It will be difficult for Ria to distinguish red and pink colours.
2. Ria will find difficulty in sensing hot and cold things.
3. It is not safe for Ria to cross the busy road without assistance.
4. Ria can feel air.

a) 3 and 4
b) 1, 3 and 4
c) 1, 2 and 4
d) 2 only

21. Math column I with column II and select the correct option.

	Column I (Means of Transport)		Column II (Importance)
1	Rickshaw	a	Fastest means of transport
2	Aeroplane	b	Best for the transport of petrol
3	Ship	c	Best for door to door service

a) 1-a, 2-c, 3-b
b) 1-c, 2-b, 3-a
c) 1-b, 2-a, 3-c
d) 1-c, 2-a, 3-b

22. Complete the following paragraph by selecting the option with the correct sequence of words.

Moving air is called _____. Air takes up_____. Animals and plants need air to _____. Fast and strong winds can cause a_____.

a) Wind, space, breathe, storm
b) Storm, food, walk, damage
c) Wind, energy, breathe, glider
d) Soil, energy, see, water

Section-4, English

(2.5 marks for correct answer. 0.50 mark will be deducted for wrong answer)

23. Fill in the blank with the correct word.

I love _____ apples but my brother prefers bananas.

a) An
b) The
c) A
d) None of these

24. Select the option indicating the correct parts of speech.

Identify the adjective.

a) She
b) And
c) Great
d) Truth

25. CHOOSE THE CORRECT OPTION:

The little blue birds sitting on the branch of the big mango tree made sweet sound in the sunny morning.

The words little blue, big, sweet and sunny are

a) Adjectives
b) Adverbs
c) Nouns
d) Conjunctions

26. Select the correct option for the below-given question.

The plural of 'hippopotamus' is _____.

a) Hippopotamus
b) Hippopotamuses
c) Hippopatamuss
d) Hippopotumus

27. Select the option correctly describing the underlined.

Ramesh is my friend. <u>He</u> is very tall.

a) Preposition
b) Adjective
c) Conjunction
d) Pronoun

28. Find the odd word.
a) Ladle
b) Fork
c) Spoon
d) Saucer

29. Fill in the blank with the most suitable word.

Pour juice _____ my glass.

a) In
b) Into
c) Within
d) fa of these

30. Select the correct choice.

Which is the action word?

a) Think
b) Mink
c) Tank
d) Pink
e)

Section-5, Scholars Section

(4 marks for correct answer. 1.50 mark will be deducted for wrong answer)

31. What time is it when it is half an hour to 12 midnight?
a) 11:30 am
b) 11:30 pm
c) 12:30 am
d) 11 pm

32.

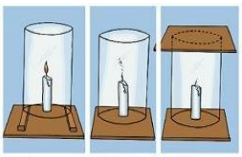

Fig a Fig b Fig c

What does the given picture show?

a) Air is needed by plants
b) Air is needed for burning
c) Moving air is called wind
d) Air is needed for moving things

33.

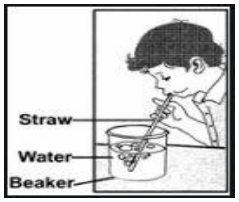

Fill the correct option.

Observe the figure given below. A boy blows air into a beaker filled with water using a straw.

We see bubbles in the water due to

a) Air
b) Particles
c) Straw
d) Energy

34. Which of the following is incorrect?
a) 210 + 101 - 10 < 120 + 110 - 15
b) 120 + 110 - 15 < 110 + 120 + 15
c) 825 + 123 - 13 > 123 + 325 - 180
d) 125 + 120 - 10 < 125 + 120 + 10

35. Read the following riddle carefully.

Bray, bray, bray is my sound. On land 'I' am found, and I am also known as 'beast of burden'.

Question: - Which of the given animals best signifies 'I' in the riddle?

a) Bird
b) Cow
c) Donkey
d) Elephant

Indian School Talent Search Exam (ISTSE)

Sample Paper (Paper Based Exam) – Class 2

Total Questions: 35, Total Marks: 100

Answer Key									
1 - D	2 - C	3 - D	4 - B	5 - B	6 - C	7 - D	8 - D	9 - B	10 - B
11 - D	12 - C	13 - C	14 - B	15 - D	16 - D	17 - A	18 - A	19 - B	20 - B
21 - D	22 - A	23 - D	24 - C	25 - A	26 - B	27 - D	28 - D	29 - B	30 - A
31 - B	32 - B	33 - A	34 - A	35 - C					

Copyright © https://istse.org